Cambridge International Examinations
Cambridge Ordinary Level

GEOGRAPHY **2217/23**

Paper 2 **October/November 2016**

INSERT

2 hours 15 minutes

READ THESE INSTRUCTIONS FIRST

This Insert contains Photograph A for Question 4, Fig. 8, Table 1 and Photograph B for Question 7, and Figs. 12 and 13 for Question 8.

The Insert is **not** required by the Examiner.

This document consists of **7** printed pages and **1** blank page.

DC (ST/JG) 116663/2
© UCLES 2016

CAMBRIDGE International Examinations

[Turn over

https://xtremepape.rs/

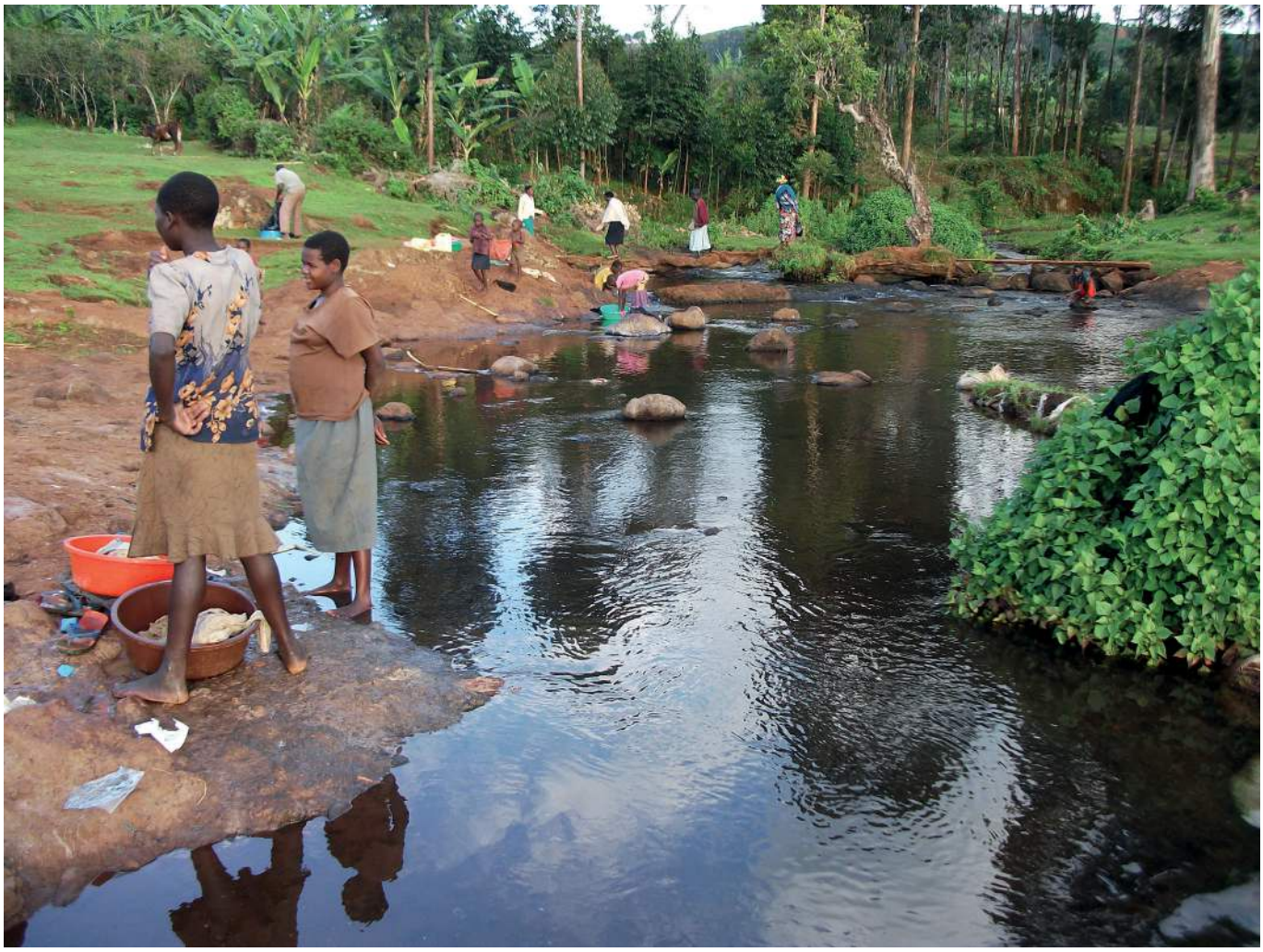

Photograph A for Question 4

https://xtremepape.rs/

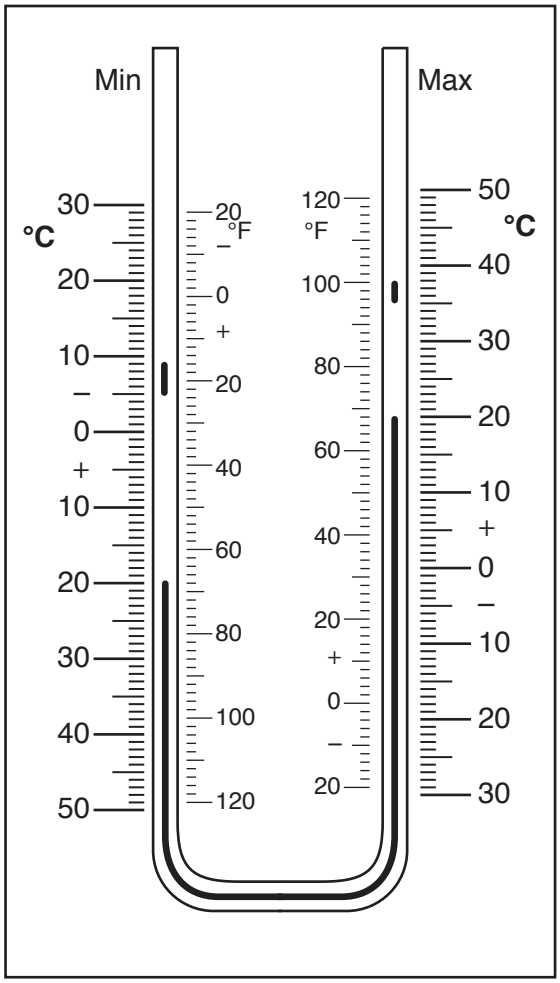

Fig. 8 for Question 7

A minimum-maximum thermometer

https://xtremepape.rs/

Table 1 for Question 7

Students' measurements

Date in January	Atmospheric pressure (mb)	Maximum temperature (°C)	Rainfall (mm)
6	1007	12	4.1
7	**1012**	**12**	2.5
8	1020	11	0
9	1014	11	3.2
10	**1019**	**9**	0
11	1017	5	0
12	1012	10	2.7
13	1012	7	3.9
14	1022	4	0
15	1015	5	1.6
16	1017	6	0.8
17	1017	7	0.5
18	1002	8	7.5
19	1003	6	9.3
20	**1008**	5	**2.8**

© UCLES 2016

https://xtremepape.rs/

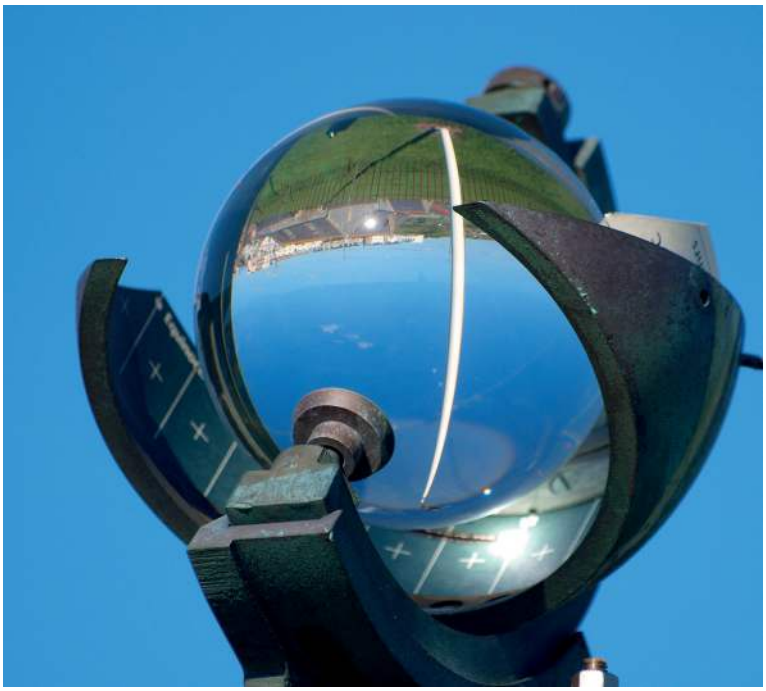

Photograph B for Question 7

https://xtremepape.rs/

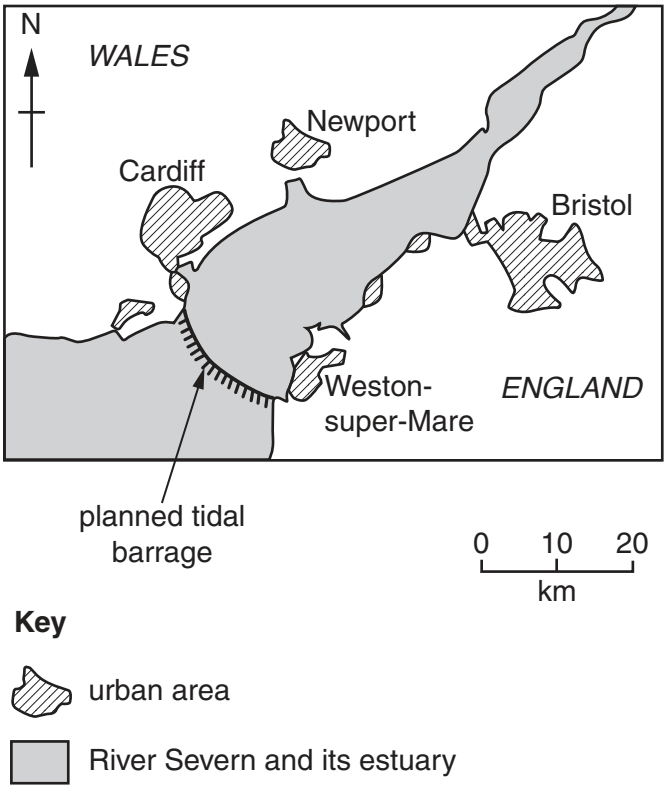

Fig. 12 for Question 8

River Severn estuary

https://xtremepape.rs/

Fig. 13 for Question 8

Questionnaire

Hello, I am studying geography at Weston Secondary School. Please could you answer the following questions to help me complete my geography fieldwork?

☐ Male ☐ Female

Age: ☐ Under 20 ☐ 20–35 ☐ 36–50

☐ 51–65 ☐ Over 65

Do you think that generating electricity by tidal power is a good idea?

☐ Yes ☐ No

Give a reason for your answer .....

.....

Do you think this local area is a good location in which to build a tidal barrage?

Please circle the alternative which matches your opinion about each statement.

The tidal barrage will threaten natural habitats of seabirds and fish.

Agree strongly Agree Disagree Disagree strongly

There will be a lot of disruption to the area whilst the barrage is being built.

Agree strongly Agree Disagree Disagree strongly

The tidal barrage will spoil the view of the estuary.

Agree strongly Agree Disagree Disagree strongly

The tidal barrage will be a tourist attraction.

Agree strongly Agree Disagree Disagree strongly

The tidal barrage will help to stop flooding in the local area around the estuary.

Agree strongly Agree Disagree Disagree strongly

Construction of the barrage will create jobs in the area.

Agree strongly Agree Disagree Disagree strongly

Thank you for your time.

© UCLES 2016

https://xtremepape.rs/

BLANK PAGE

Permission to reproduce items where third-party owned material protected by copyright is included has been sought and cleared where possible. Every reasonable effort has been made by the publisher (UCLES) to trace copyright holders, but if any items requiring clearance have unwittingly been included, the publisher will be pleased to make amends at the earliest possible opportunity.

To avoid the issue of disclosure of answer-related information to candidates, all copyright acknowledgements are reproduced online in the Cambridge International Examinations Copyright Acknowledgements Booklet. This is produced for each series of examinations and is freely available to download at www.cie.org.uk after the live examination series.

Cambridge International Examinations is part of the Cambridge Assessment Group. Cambridge Assessment is the brand name of University of Cambridge Local Examinations Syndicate (UCLES), which is itself a department of the University of Cambridge.

© UCLES 2016

https://xtremepape.rs/